NUMBER BONDS TO 10

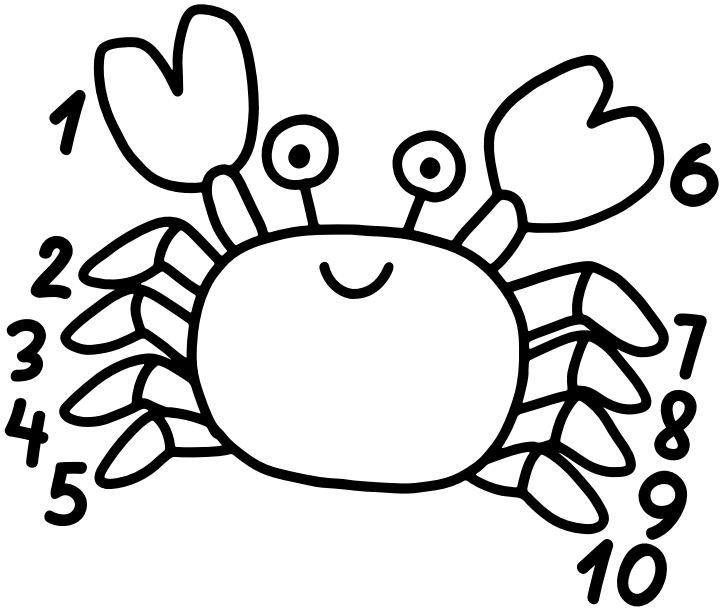

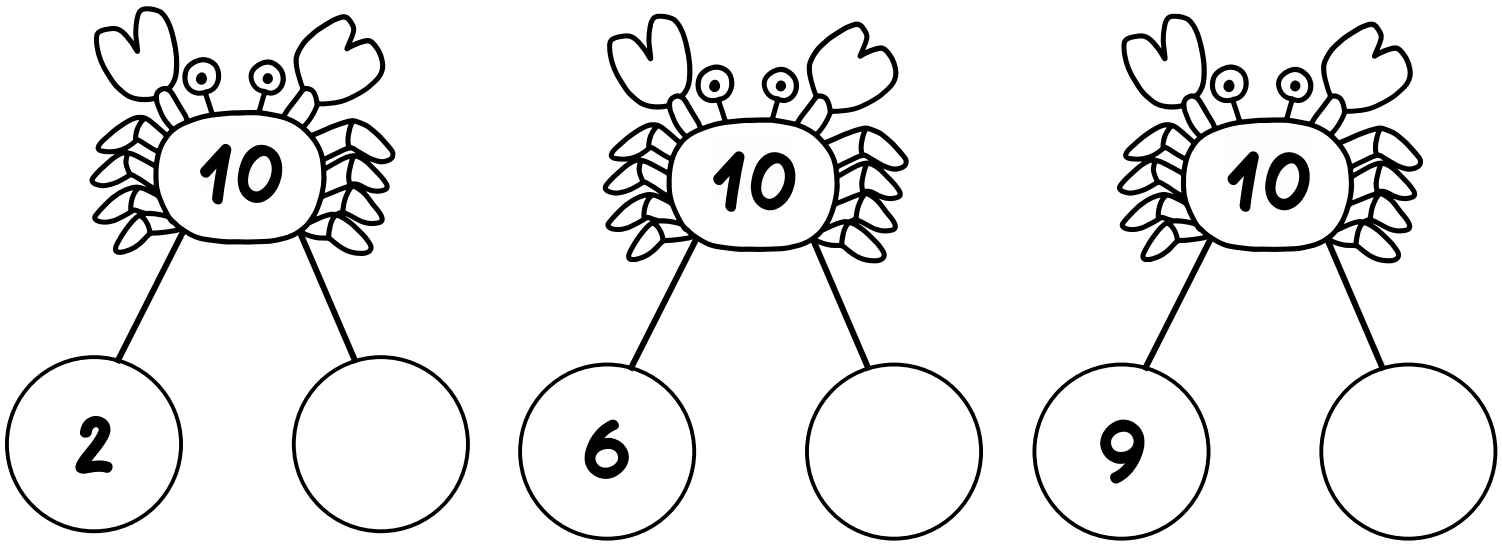

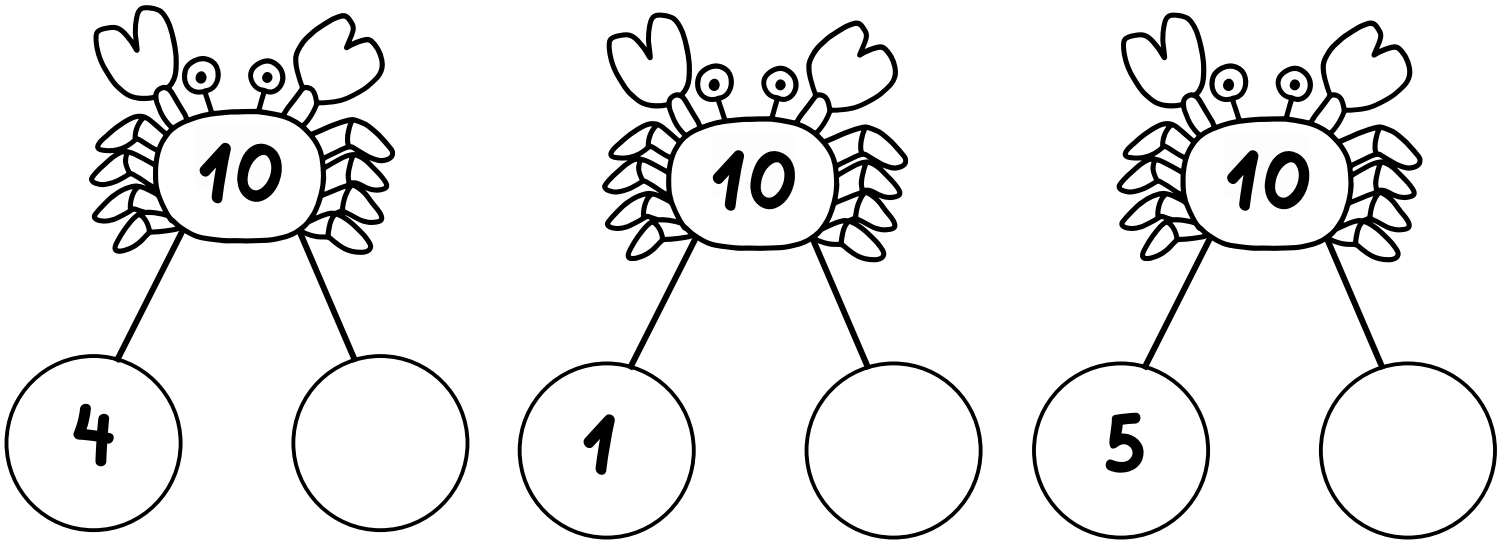

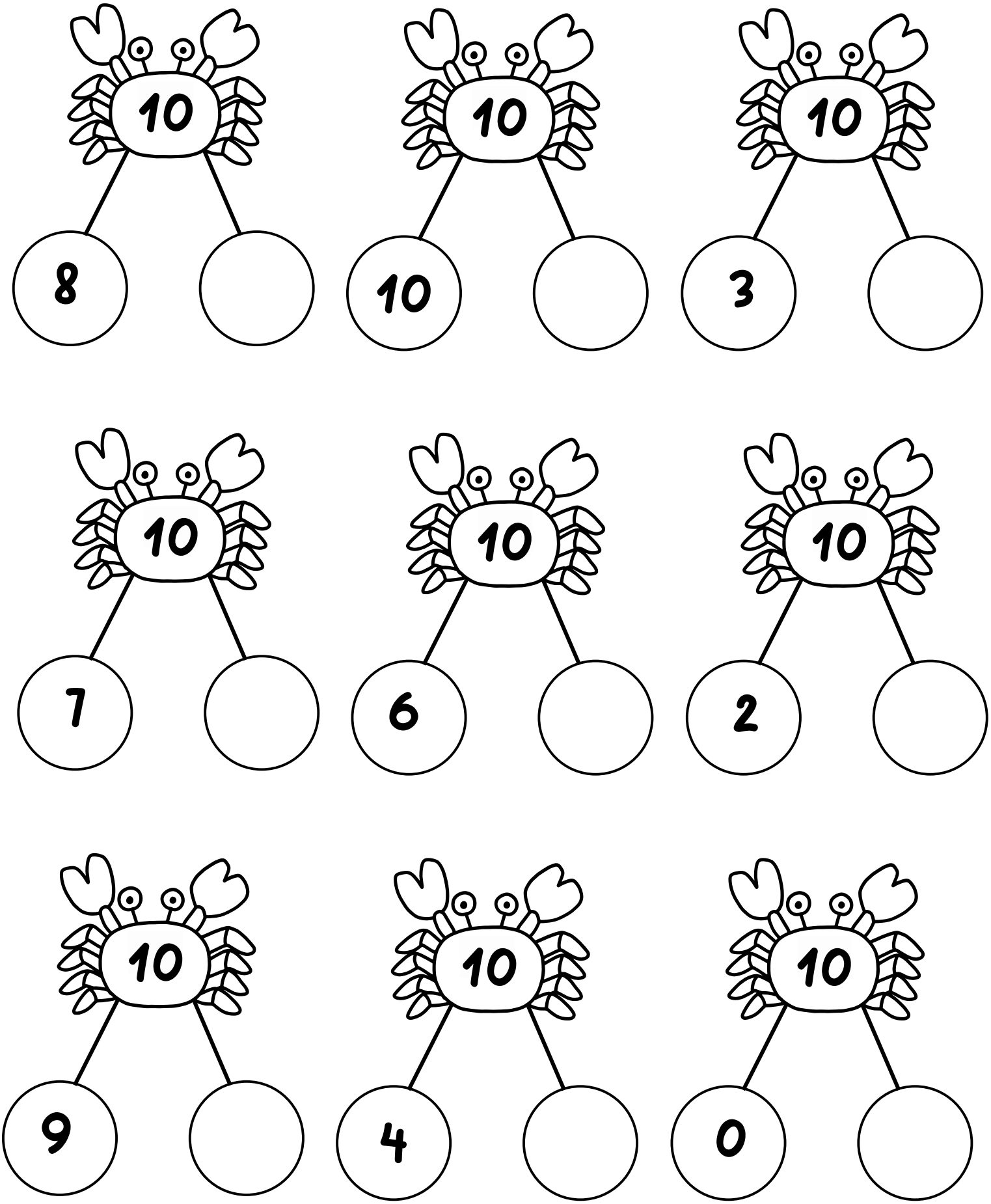

Did you know that crabs have 10 legs?

To work out your number bonds to 10 - try counting their legs!

10
8
10
10
10
3
10
7
10
6
10
2
10
9
10
4
10
0

NUMBER BONDS TO 10 - ANSWERS

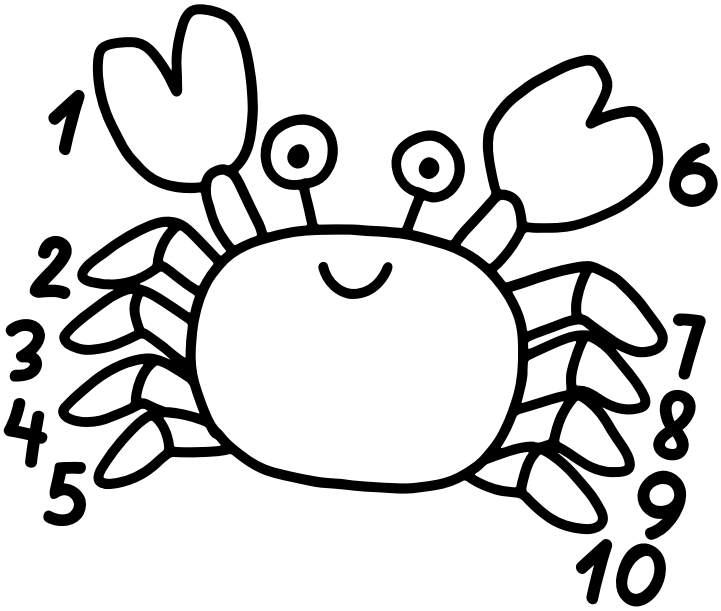

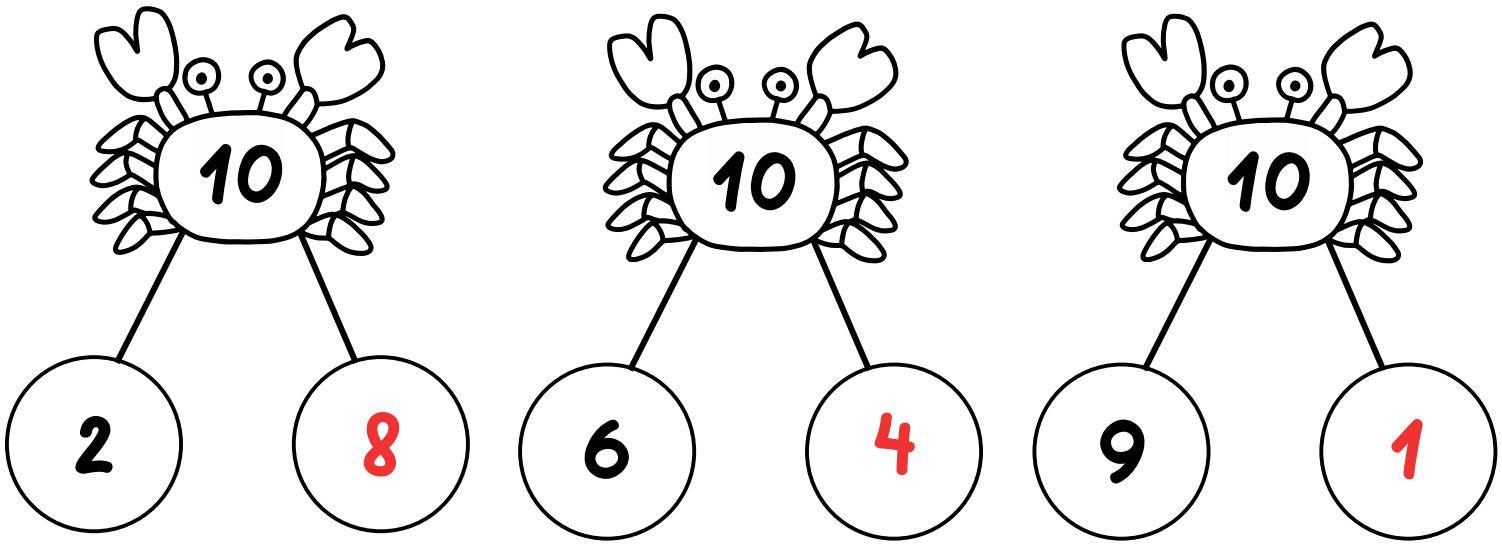

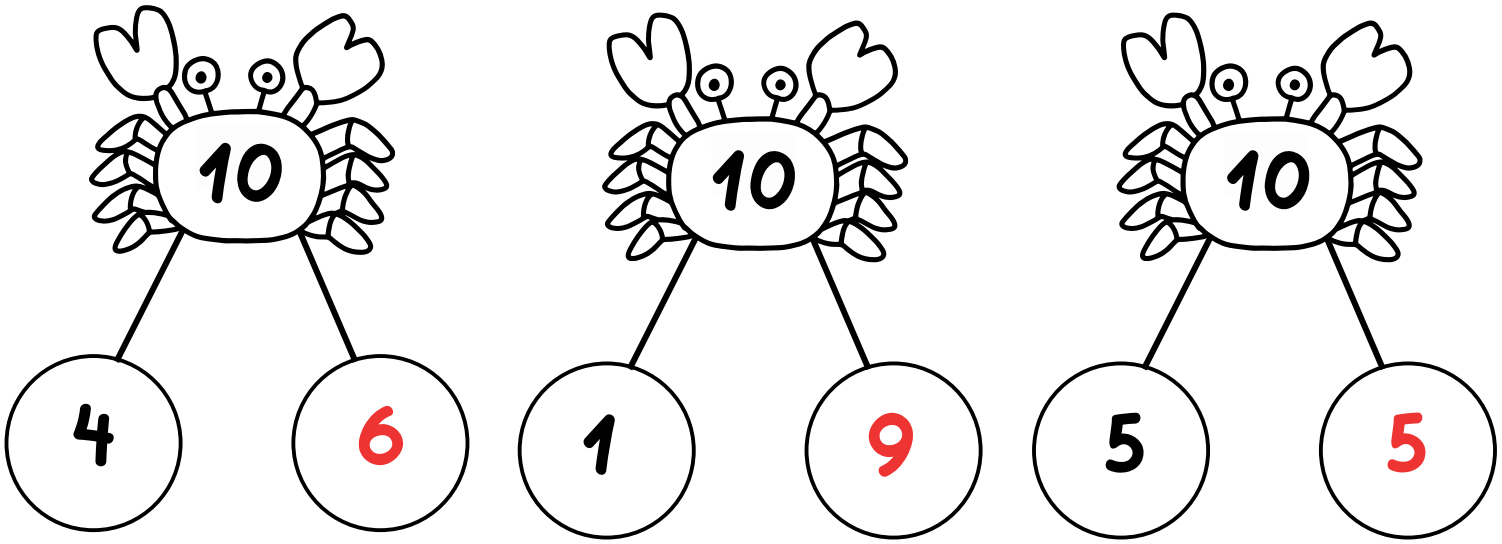

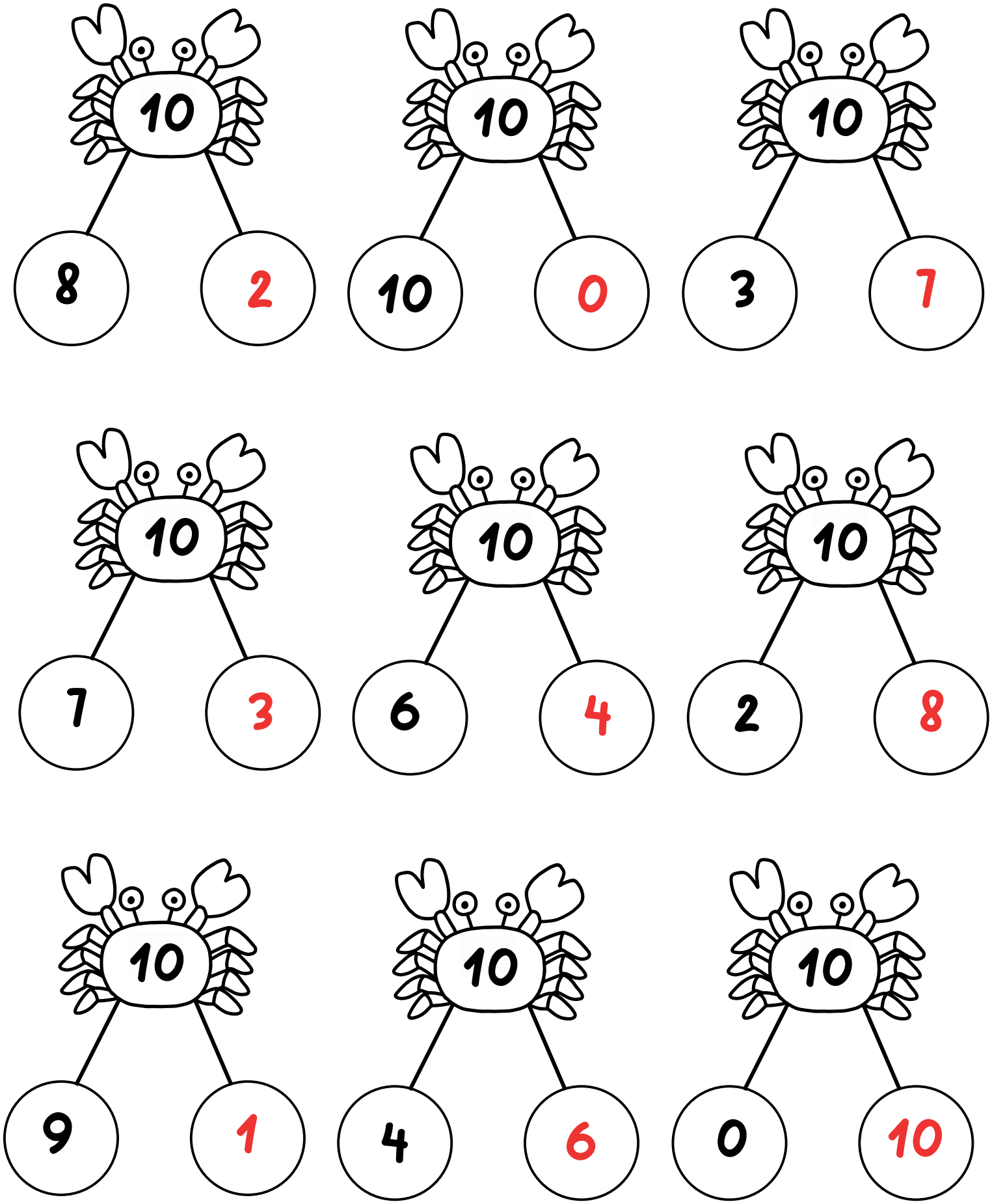

Did you know that crabs have 10 legs?

To work out your number bonds to 10 - try counting their legs!

10
8
2
10
10
0
10
3
7
10
7
3
10
6
4
10
2
8
10
9
1
10
4
6
10
0
10